Recuperació de pendents

2017-2018

Assignatura: Dibuix Tècnic I
Professor: Toni Viamonte
Curs: 2017-18

Treballs d'estiu per a la recuperació de Dibuix Tècnic I.

A continuació tens una sèrie d'exercicis que et seran molt útils per a superar l'examen de recuperació de l'assignatura.

Impresos tens uns d'exercicis destinats a comprendre la visualització de les figures en 3 dimensions. Es tracta de dibuixar la planta, alçat i perfil de les figures de la col·lecció presentada.

En els enllaços que disposes a continuació trobaràs els temes de geometria plana i sistema dièdric. Són exercicis d'un nivell similar als exposats a classe. Imprimeix-i tracta de resoldre'ls amb l'ajuda dels apunts i llibre de classe.

L'últim enllaç et portarà a la pàgina de la UIB a la qual pots trobar els models d'exàmens de selectivitat de totes les assignatures (Apartat «Altra informació d'interes»). Cerca la signatura de Dibuix Tècnic II i selecciona els exercicis de perspectiva axonomètrica o cavallera proposats. També disposes de la solució per a comprovar els teus resultats.

Traçats geomètrics
http://dibujo.iespadremanjon.es/index.php/component/jdownloads/category/42-trazados-geom-1-bach?Itemid=-1

Sistema dièdric
http://dibujo.iespadremanjon.es/index.php/component/jdownloads/category/42-trazados-geom-1-bach?Itemid=-1

Models UIB
http://estudis.uib.cat/grau/acces/batxiller/

Per a consultes puntuals podeu contactar amb mi a *epvcide2010@gmail.com*

Sort amb el treball i bon estiu !!!

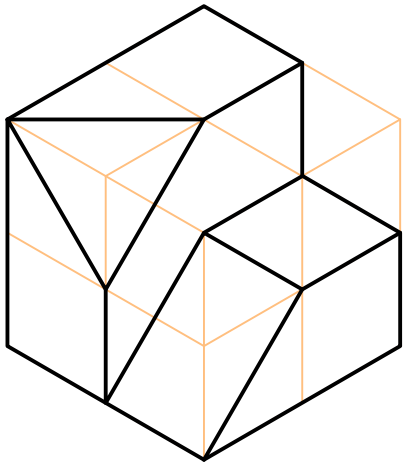

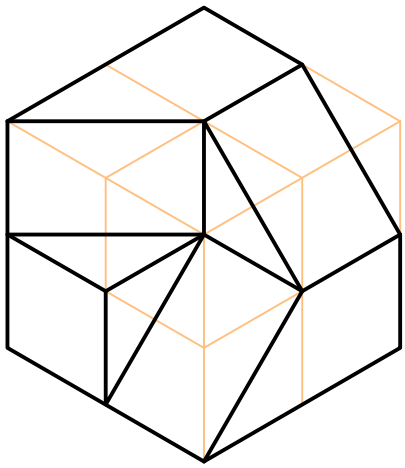

Dibujar las vistas (planta, alzado y perfil izquierdo) de las piezas representadas en isométrica.

DIBUJO TÉCNICO I **I.E.S. PADRE MANJÓN** GRANADA / Dpto. de DIBUJO Profesor: Manuel M. Vela	Título **Vistas 1**	Fecha	Nº 50
	Nombre y apellidos	Curso / Grupo	Vº

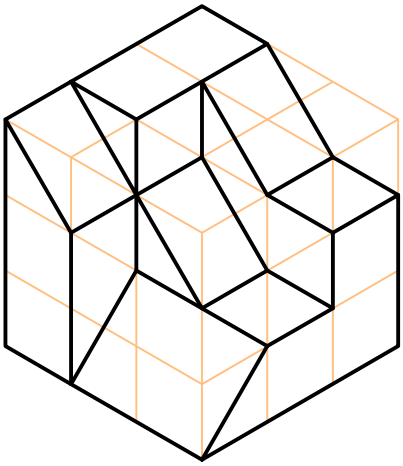

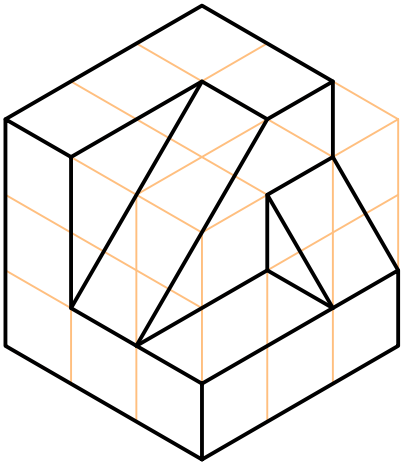

Dibujar las vistas (planta, alzado y perfil izquierdo) de las piezas representadas en isométrica.

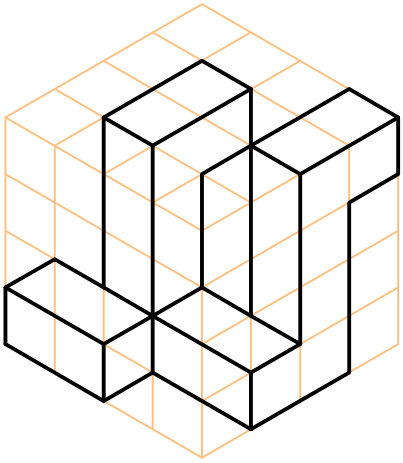

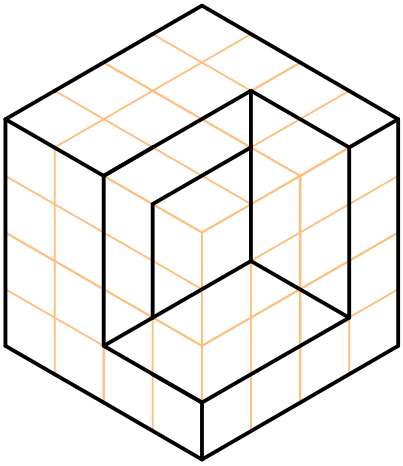

Dibujar las vistas (planta, alzado y perfil izquierdo) de las piezas representadas en isométrica.

DIBUJO TÉCNICO I **I.E.S. PADRE MANJÓN** GRANADA / Dpto. de DIBUJO Profesor: Manuel M. Vela	Título **Vistas 3**	Fecha	Nº 52
	Nombre y apellidos	Curso / Grupo	Vº

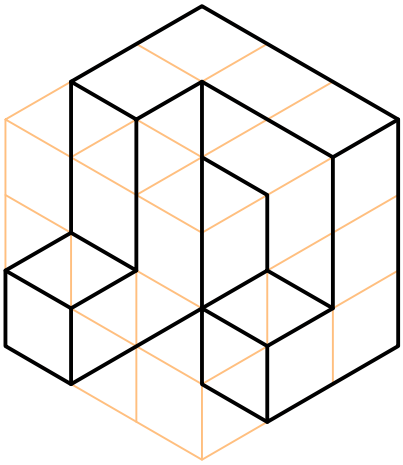

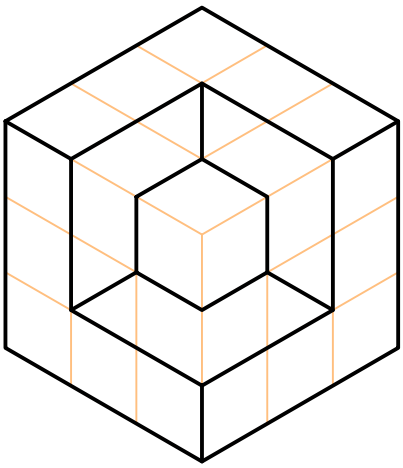

Dibujar las vistas (planta, alzado y perfil derecho) de las piezas representadas en isométrica.

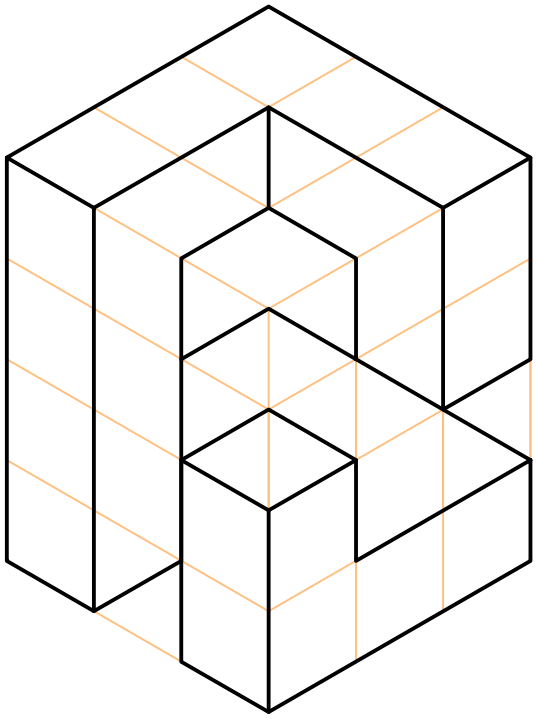

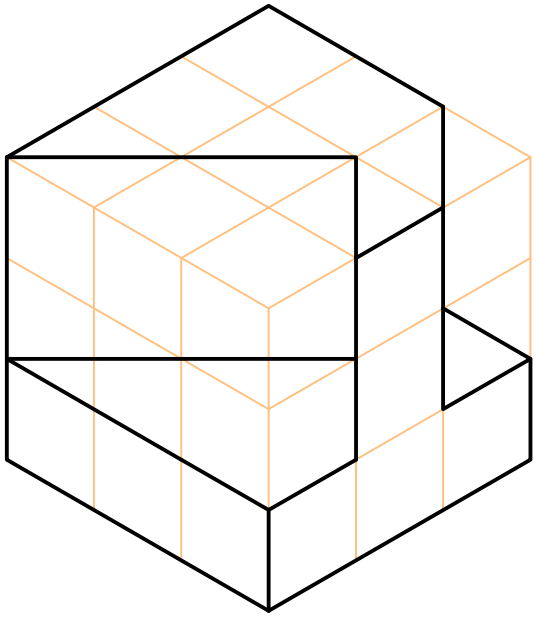

Dibujar las vistas (planta, alzado y perfil izquierdo) de las piezas representadas en isométrica.

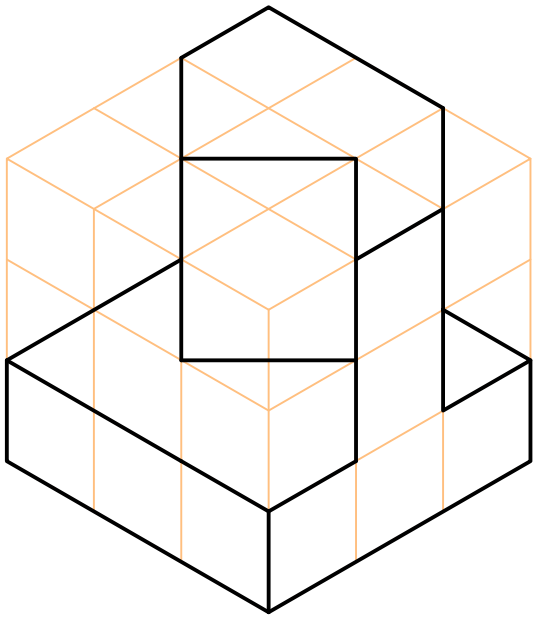

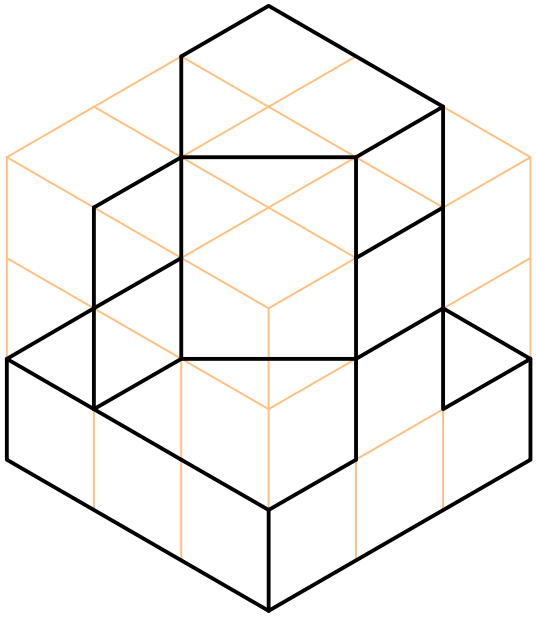

Dibujar las vistas (planta, alzado y perfil izquierdo) de las piezas representadas en isométrica.

DIBUJO TÉCNICO I **I.E.S. PADRE MANJÓN** GRANADA / Dpto. de DIBUJO Profesor: Manuel M. Vela	Título **Vistas 6**	Fecha	Nº 55
	Nombre y apellidos	Curso / Grupo	Vº

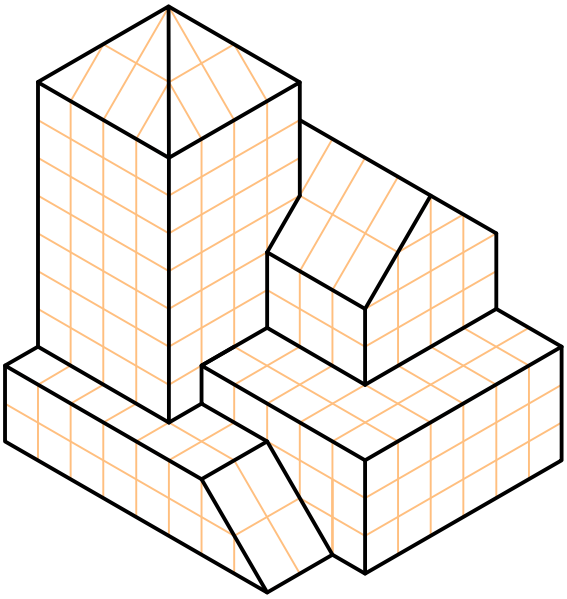

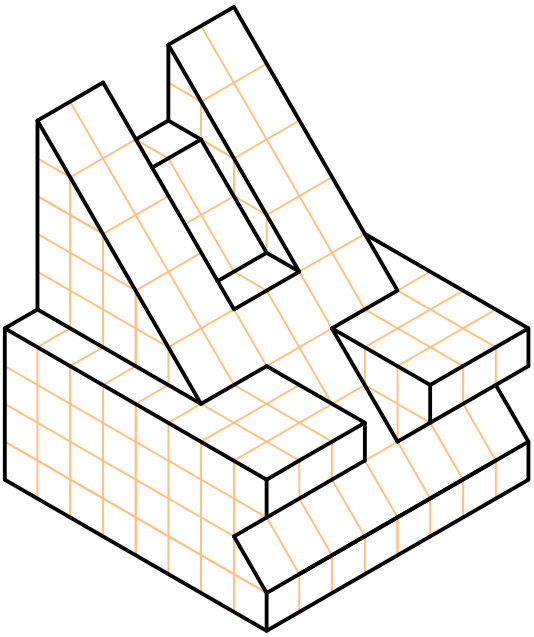

Dibujar las vistas (planta, alzado y perfil izquierdo) de las piezas representadas en isométrica.

DIBUJO TÉCNICO I **I.E.S. PADRE MANJÓN** GRANADA / Dpto. de DIBUJO Profesor: Manuel M. Vela	Título **Vistas 7**	Fecha	Nº 56
	Nombre y apellidos	Curso / Grupo	Vº

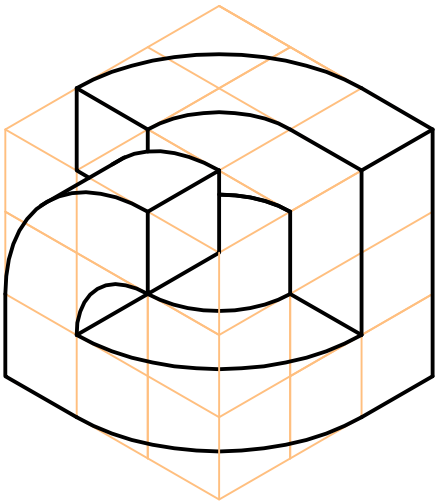

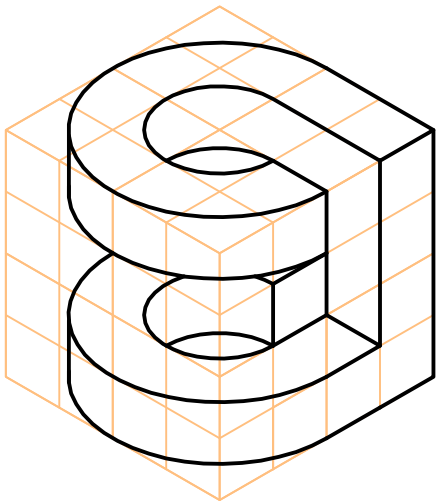

Dibujar las vistas (planta, alzado y perfil derecho) de las piezas representadas en isométrica.